highfield Middle School

Key Stage 2 SATs

Tuesday May 9th – Friday May 12th 2023

KS2 SATs

- KS2 SATs for English and Maths reflect the updated national curriculum, and are more difficult than they were a few years ago.
- These tests are both set and marked externally.
- Things are now ‘back to normal’ after Covid disruption
- Writing is not assessed through tests. Teachers make a judgement based on each pupil’s work. This is externally moderated.

How will Key Stage 2 SATs be marked?

The children will be given the following:

- a raw score (number of raw marks awarded)
- a scaled score
- confirmation of whether or not they attained **the expected standard** set by the Department for Education
- In 2022, 59% of children nationally reached the expected standard in Reading AND Writing AND Maths
- In individual subjects, around 70% achieve the expected standard and around 20% achieve greater depth/higher standard

Scaled Score Information
https://www.gov.uk/guidance/scaled-scores-at-key-stage-2

When will KS2 SATs take place in 2023?

The 2023 SATs schedule is as follows:

Tuesday	9th May	English Grammar, punctuation and spelling	
Wednesday	10th May	English Reading	
Thursday	11th May	Mathematics	Paper 1: arithmetic;
			Paper 2: reasoning
Friday	12th May	Mathematics	Paper 3: reasoning

Before SATs

- Mock SATs (27th Feb - 3rd March)
- Extra time
- Attendance
- Easter homework/revision pack

During SATs week

- Attendance
- Early nights
- Breakfast
- School open from 8:30 each morning

The Reading Test

The reading test is a single paper with questions based on three passages of text, which are of increasing difficulty. It is one hour long, therefore, working quickly and efficiently is vital. The children must refer back to the text to answer the questions. They will need to use a variety of reading skills to answer the questions:

Vocabulary - find the meaning of words in context. *E.g. 'Find and copy one word that means it is a dark day'*

Infer - Use clues in the text to form your answer, E.g 'Why is space tourism impossible for most people?'

Predict - predict what might happen from the details given in the text. E.g. 'What do you think the character may do next?'

Explain - form an answer and justify with evidence from the text. E.g. 'Explain how the astronaut felt about being in space?'

Retrieve - find and record key information. *E.g. 'What does the bear eat?'*

Summarise - Summarise the main ideas. *E.g. 'Number the events below to show the order in which they happen in the story'*

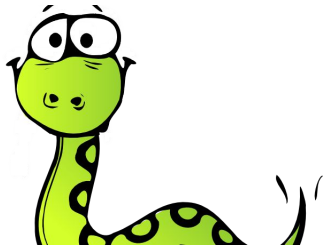

V I P E R S

Space Tourism

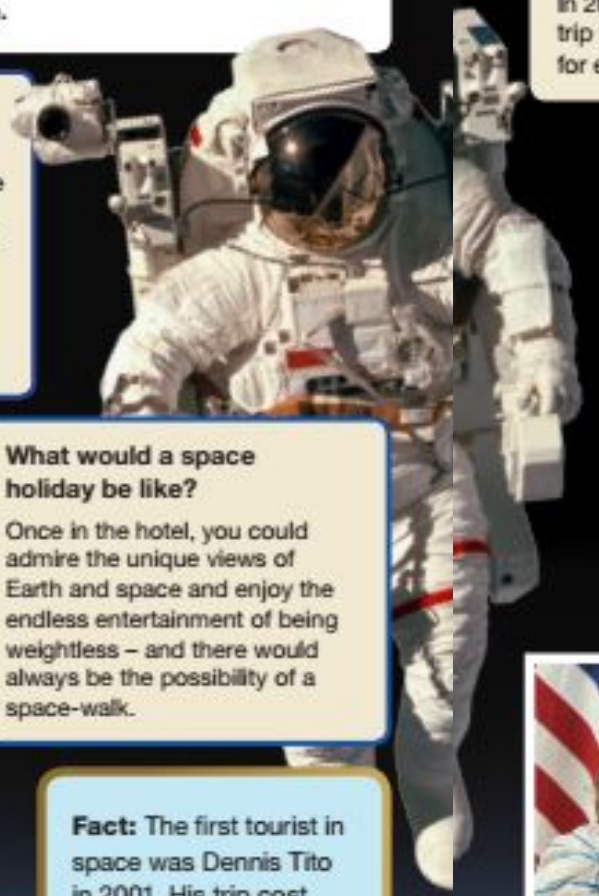

In 1969, a man walked on the Moon for the first time. After this, many people thought that space travel would be available by the year 2000 and that we would all be space tourists. However, here we are in 2015 and space tourism is still an impossible dream for most of us. It is a reality for only a very few, very rich, people.

How would you get to your space hotel?

In the future there may be hotels in space for all the tourists. It wouldn't take long for the space shuttle to get out of the Earth's atmosphere. Then, without Earth's gravity, you would become weightless. Arrival at the hotel would be like an aeroplane parking at an airport, but you would leave the cabin floating along the access tube, holding on to a cable.

Fact: The Russian Space Agency offers flights on board a spacecraft to the International Space Station (ISS), where people can stay. The ISS was built in 1998 and is so big that it can be seen from Earth. Tickets to the ISS are very limited.

What would a space holiday be like?

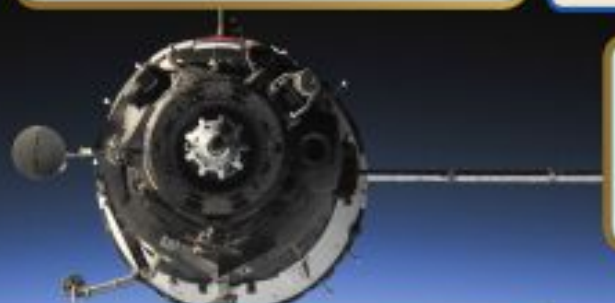

Once in the hotel, you could admire the unique views of Earth and space and enjoy the endless entertainment of being weightless – and there would always be the possibility of a space-walk.

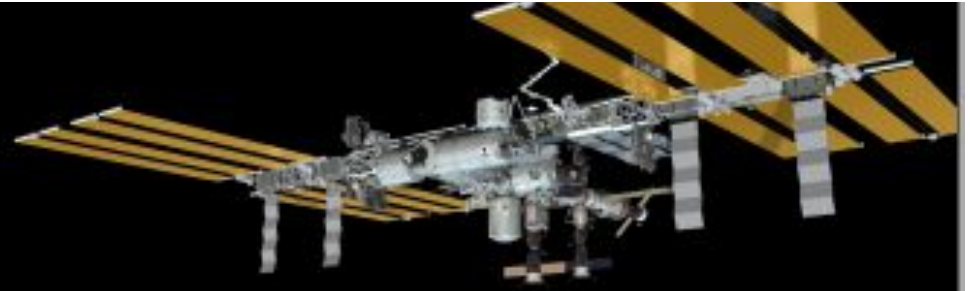

Fact: The first tourist in space was Dennis Tito in 2001. His trip cost him around £14 million.

Who has already had a holiday in space?

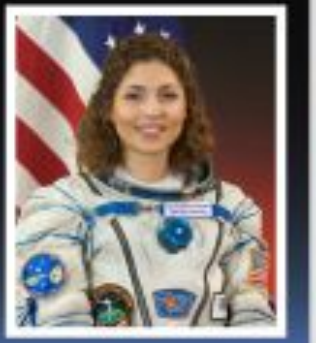

In 2006, Anousheh Ansari became the first female space tourist when she made the trip from Russia to the International Space Station (ISS). Anousheh stayed on the ISS for eight days and kept a blog (an online diary). Parts of her blog are shown here.

Anousheh's Space Blog

September 25th

Everyone wants to know: how do you take a shower in space? How do you brush your teeth? Well my friends, I must admit keeping clean in space is not easy! There is no shower with running water. Water does not 'flow' here, it 'floats' – which makes it a challenging act to clean yourself. There are wet towels, wet wipes and dry towels that are used. Now brushing your teeth in space is another joy. You cannot rinse your mouth and spit after brushing, so you end up rinsing and swallowing. Astronauts call it the 'fresh mint effect'.

September 27th

Being weightless has some wonderful advantages. You can lift a really heavy object with one hand and move it around with one finger. You can fly and float around instead of walking. You can do somersaults at any age. Everything is effortless. If you want to move forward, you slightly touch a wall with one finger and you start moving in the opposite direction. If you have left your book at the other side of the module, no problem – you ask someone close to it to send it to you. That means they pick it up and very gently push it towards you, and here it is – your book flying to you all the way from the other side.

Questions 1–15 are about *Space Tourism* (pages 4–6).

1 Look at the introduction.

Why is space tourism *impossible* for most people?

_____

_____

1 mark

Inference question.

The student must know where to look for the answer *(the introduction is the first box)*, read the clues, and form their answer.

E.G. It is too expensive for most people (the clue was 'only a very few, very rich people)

2 How would you get from the spacecraft to the space hotel?

_____

_____

1 mark

Retrieval Question

The student must use key words in the question to help them find the section with the answer

E.G. Floating down a tube holding a cable (In the section titled 'How would you get to your space hotel')

9 Look at Anousheh's blog entry for September 27th.

Explain how Anousheh felt about being in space that day.

_____

_____

_____

_____

2 marks

Point- Evidence Questions
The student is expected to read the clues, come up with an answer, then add some evidence from the text to support their answer.

E.*G. She liked being in space very much (point - 1 mark) because she enjoyed being able to do somersaults and flying around (evidence - 1 mark).*

Spelling, Punctuation and Grammar Test

The grammar, punctuation and spelling test will consist of two parts:

- a **grammar and punctuation paper** requiring short answers, lasting 45 minutes; and
- a **spelling test of 20 words**, lasting around 15 minutes.

The grammar and punctuation test will include two of questions:

- **Selected response**, e.g. ‘Identify the adjectives in the sentence below’
- **Constructed response**, e.g. ‘Correct/complete/rewrite the sentence below,’ or, ‘The sentence below has an apostrophe missing. Explain why it needs an apostrophe.’

9 Which sentence uses an **apostrophe** correctly?

Tick **one**.

The children's clothes were hanging up.	✓
The childrens' clothes were hanging up.	☐
The childrens clothe's were hanging up.	☐
The childrens clothes' were hanging up.	☐

Understanding of punctuation
The student needs to know children is already plural - therefore the apostrophe goes before the 's'.

Answer: The Children's clothes were hanging up.

13

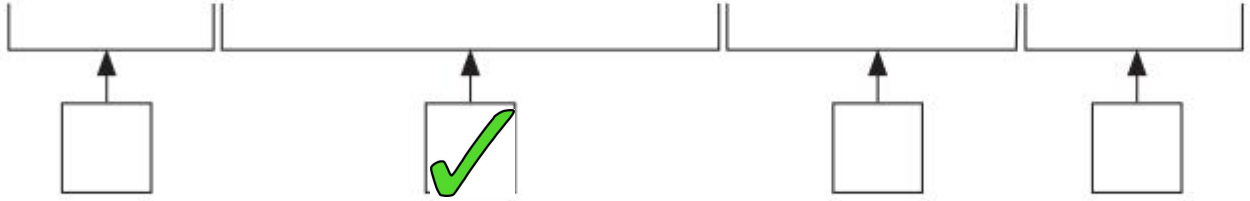

Tick one box to show which part of the sentence is a **relative clause**.

The table which is made of oak is now black with age.

Knowledge of a grammar term

The student must use knowledge of relative clauses to identify that part of the sentence.

16

What is the name of the **punctuation mark** used between the two main clauses below?

My sister loves team sports; my brother, on the other hand, prefers individual sports – such as athletics.

A semicolon

Understanding of punctuation and clauses in a sentence
The student must use knowledge of semicolons and clauses in a sentence to identify the correct punctuation.

24 Rewrite the sentence below, adding a **subordinate clause**. Remember to punctuate your answer correctly.

The children played on the swings.

24
G3.4
	Award 1 mark for a grammatically correct sentence containing a subordinate clause and using correct punctuation, e.g.
	• *The children played on the swings until it was late.*
	• *The children, who went to my school, played on the swings.*
	• *The children, chattering happily, played on the swings.*
	• *Before going to school, the children played on the swings.*
	
	Do not accept:
	• punctuation errors
	• responses that use a phrase instead of a subordinate clause, e.g.
	  • *The children played on the swings until tea time.*
	• responses that rewrite the sentence by adding another main clause, e.g.
	  • *The children played on the swings and then they went home.*
		1m

Commentary: This question assesses subordinate clauses.		

Spelling Test

The children are tested on words from Year 3, 4, 5 and 6. There are 20 spellings which increase in difficulty. The children (and staff) do not know what the spellings are until the start of the test.

1)The children were …….. to go on the ride next.

2) Out of ……., the children walked along the left hand side of the corridor.

3) Mr Bell struggled with the …… of some of the words in the spelling test.

1)guaranteed

2)convenience

3)pronunciation

How to support your child with English

- Encourage them to read their library book - and quiz- regularly
- When reading with your child, discuss the meaning and spelling of new words they discover and the use of punctuation
- Help your child learn the spellings that are sent home
- Support them with grammar and punctuation homework
- Practise skills with SATs revision and question books - available from HMS at cost price!
- Free access to learning websites - Oak National Academy/BBC Bitesize

Little and often…

Writing Assessment

There is not a SATs paper for writing, however a teacher assessment using the standards for writing will be shared with parents: working towards the standard; at the expected standard; working at greater depth within the standard.

- An overall teacher judgement is made on pieces of writing completed throughout the year
- The children have to be consistently achieving the Year 6 standard to be awarded it.
- The assessments are moderated by the Local Education Authority

Maths Papers 2023

Maths SATs are out of a total of 110

- Paper 1 – Arithmetic, 40 marks (30 minutes)
- Paper 2 – Reasoning, 35 marks (40 minutes)
- Paper 3 – Reasoning, 35 marks (40 minutes)

- 2022 Threshold – 58 marks meets ‘Expected Standard’
- 2022 Threshold – 95 marks – ‘Higher Standard’

Arithmetic Paper

- Written calculations involving addition, subtraction, multiplication and division – formal written methods, including with decimals
- Finding fractions of amounts, addition, subtraction, multiplication and division with fractions, finding lowest common denominator
- Using mixed numbers and improper fractions
- Finding percentages of numbers or amounts – using x in place of ‘of’
- Place value eg multiplying and dividing by powers of 10
- Knowledge and rapid recall of prime numbers and square/cube numbers
- Rapid recall of times tables up to 12 x 12 and associated division facts

8 $2.5 + 0.05 =$

1 mark

2.55

18 $1.52 \times 6 =$

1 mark

9.12

29

$$\begin{array}{r} 678 \\ \times\ \ 54 \\ \hline \end{array}$$

Show your method

2 marks

36,612

32 $\frac{2}{5} \div 2 =$

1 mark

1/5

34

3 7 2 3 3 1

Show your method

2 marks

63

Reasoning Papers

- Calculate
- Justify
- Prove
- Precise explanations
- Compare
- Often 2 or more steps
- Reading the question

Reasoning

All areas of maths covered

- Geometry – angles, 2D and 3D shapes, coordinates, protractor
- NPV – x/ by powers of 10, Roman Numerals, primes, factors, squares
- FDP – improper/mixed, equivalents, % change
- Algebra – substitution into formula
- Measures – capacity, mass, length, volume, area, perimeter, TIME
- Ratio – recipes, scaling up/down
- Statistics – charts, graphs, tables,

Sample Reasoning Questions

A pack of paper has 150 sheets. 4 children each take 7 sheets. How many sheets of paper are left in the packet?

Write the two missing digits to make this **long multiplication** correct.

		4	$\boxed{}$
×		$\boxed{}$	6
	2	4	6
	8	2	0
1	0	6	6

2 marks

20

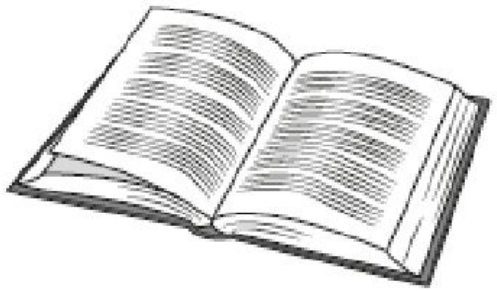

On Saturday Lara read $\frac{2}{5}$ of her book.

On Sunday she read the **other** 90 pages to finish the book.

How many pages are there in Lara's book?

Show your method

pages

2 marks

How can you help at home?

- Learn all the time tables and division facts up to 12 x 12 (All the time - in the car, in the kitchen, on a walk!)
- Practise standard written methods of addition, subtraction, multiplication and division
- Telling time - calculating durations, converting 12/24 hour time
- Measuring – when cooking (capacity/mass), walking (length), shopping (mass)
- Money – calculate change, estimate when shopping,
- Lots of online games, activities and resources out there for both tablets and laptops.

Make revision fun!

Doodle Maths

All children have a Doodle Maths and Tables account.

They have a weekly target to achieve in addition to their written Maths homework.

This is a fun, engaging way for those pupils to address gaps in their knowledge, deepen their understanding and to improve speed and accuracy.

In order to work effectively, Doodle Maths and Doodle tables should be accessed for 10 minutes every day.

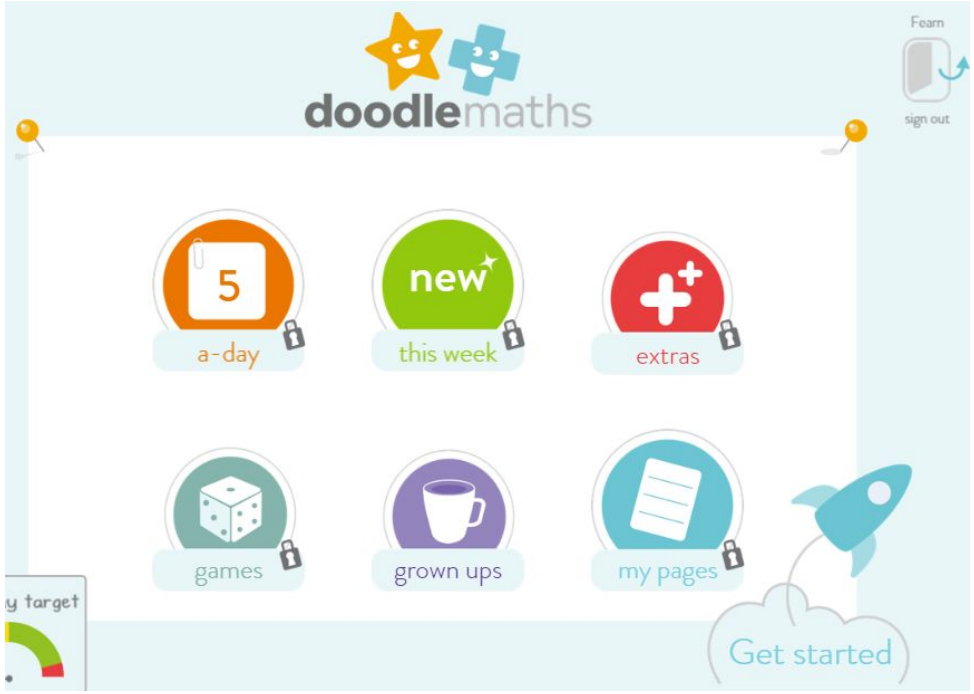

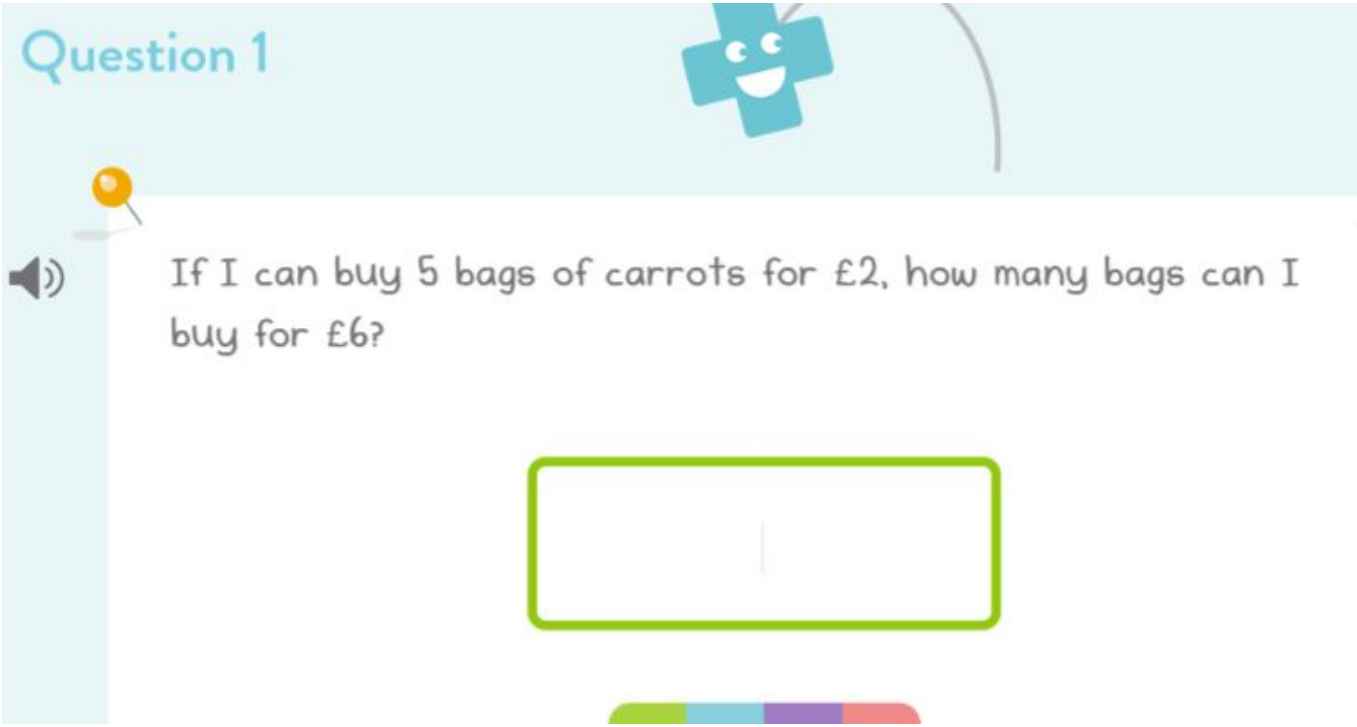

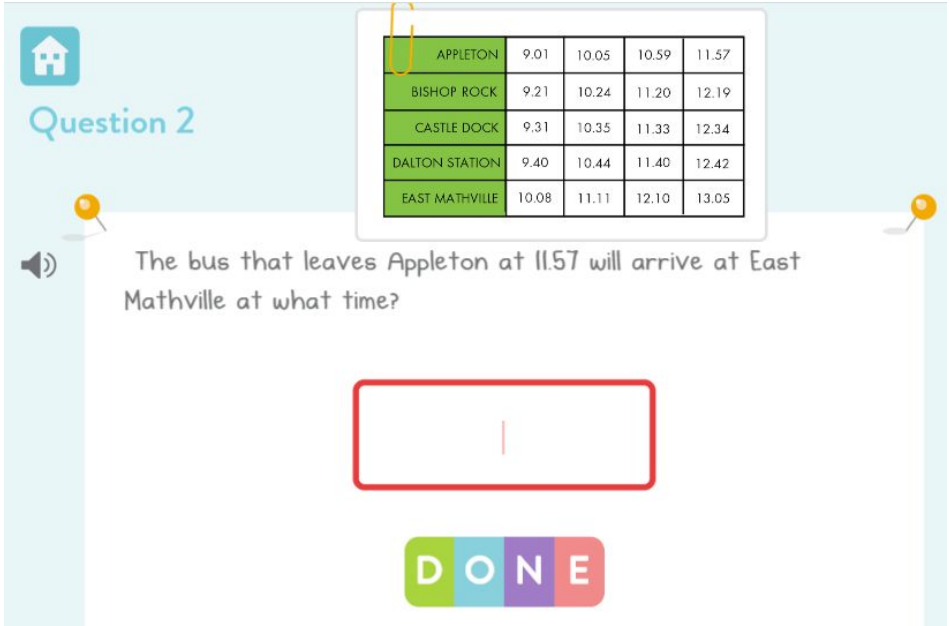

APPLETON	9.01	10.05	10.59	11.57
BISHOP ROCK	9.21	10.24	11.20	12.19
CASTLE DOCK	9.31	10.35	11.33	12.34
DALTON STATION	9.40	10.44	11.40	12.42
EAST MATHVILLE	10.08	11.11	12.10	13.05

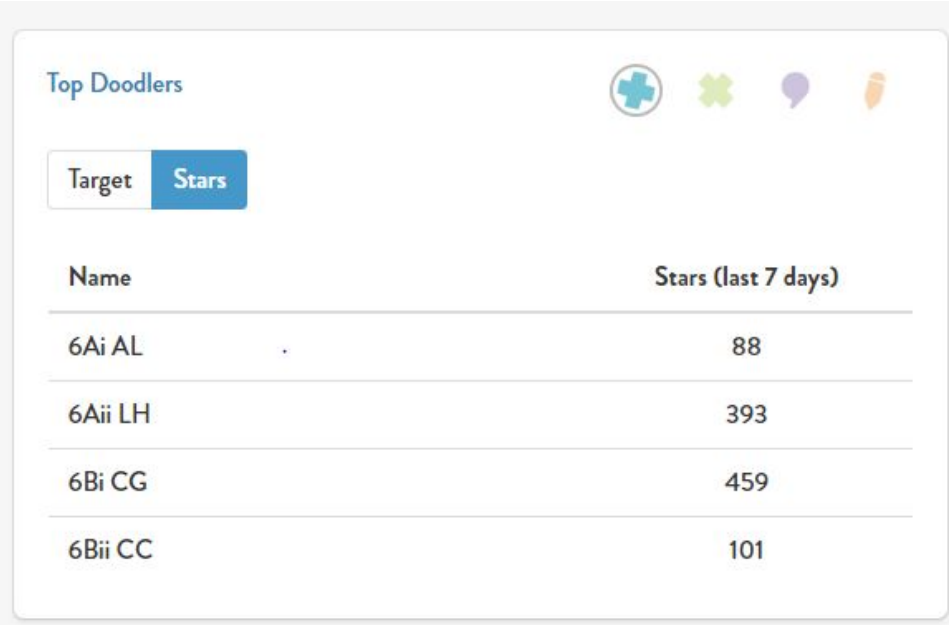

Name	Stars (last 7 days)
6Ai AL	88
6Aii LH	393
6Bi CG	459
6Bii CC	101

SAT Question Practice

This week we have also shared a revision link with all children via their Google classroom account.

This takes them to past SATs questions and links demonstrating worked answers arranged by topic.

KS2 Maths SATS Organiser 2019

Reasoning

home

11 FRACTION, DECIMAL, PERCENTAGE EQUIVALENCE

12 MULTI-STEP PROBLEM SOLVING

13 MONEY PROBLEMS

Reason It

Show Why

Show How

14 TIME

15 PROPORTION + RATIO

16 INTERPRET CHARTS

GENIUS SATS KS2 Maths
Videos For over 1500 Questions! Arithmetic Reasoning Past Papers One-A-Day Puzzle Time
Download on the App Store
Google play

MONEY PROBLEMS

Help Code: 013

13

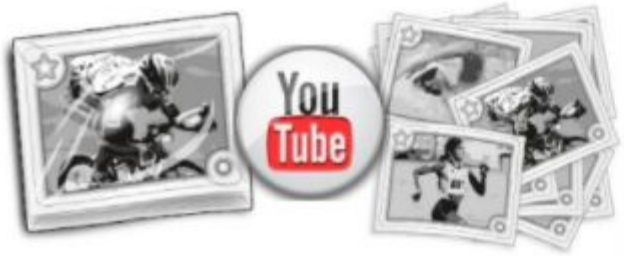

Ally and Jack buy some stickers.

Ally buys a pack of 12 stickers for £10.4

Jack buys 12 single stickers for 99p eac

How much more does Jack pay than All

Pack of 12 stickers £10.49

12 stickers 99p each

Show your method

£

GENIUS SATS KS2 Maths
Videos For over 1500 Questions! Arithmetic Reasoning Past Papers One-A-Day Puzzle Time
Download on the App Store
Google play

ROUNDING

Help Code : 019

10 Round **84,516**

to the nearest 10

to the nearest 100

to the nearest 1,000

15 Complete this table by rounding the numbers to the **nearest hundred**.

	Rounded to the **nearest hundred**
20,906	
2,090.6	
209.06	

Recommended Revision Websites

- http://www.bbc.co.uk/bitesize/ks2/ - fun games and activities for both Maths and Literacy
- https://www.mathplayground.com/thinkingblocks.html (good for bar model practice)
- https://www.cgpbooks.co.uk/interactive_ks2 - tests and games for all subjects
- http://www.offbyheart.co.uk/english/yr6_e_g.php – Games to practice SPAG and Maths skills
- http://www.compare4kids.co.uk/literacy.php - English boot camp!
- http://www.compare4kids.co.uk/spag.php - SPAG Test
- https://classroom.thenational.academy/ - Oak National Academy - resources and lessons for all National Curriculum subjects