Draw sticks and bricks to show one less and one more. The first one has been done for you.

one less		one more
10	11	12

Challenge! Think about how we can complete these rows of the table. Perhaps draw a number track to help you.

One less	…	One more