Giraffe Measuring

How many cubes tall are the giraffes? Use your cubes to measure how tall the giraffes are.
Write the number of cubes in the correct box.

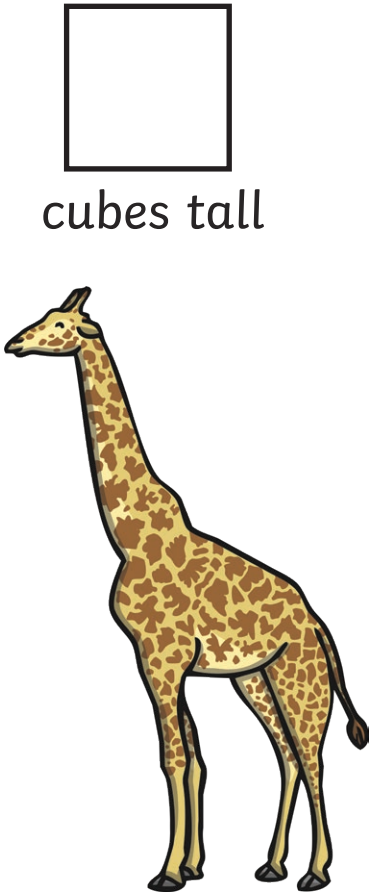

cubes tall

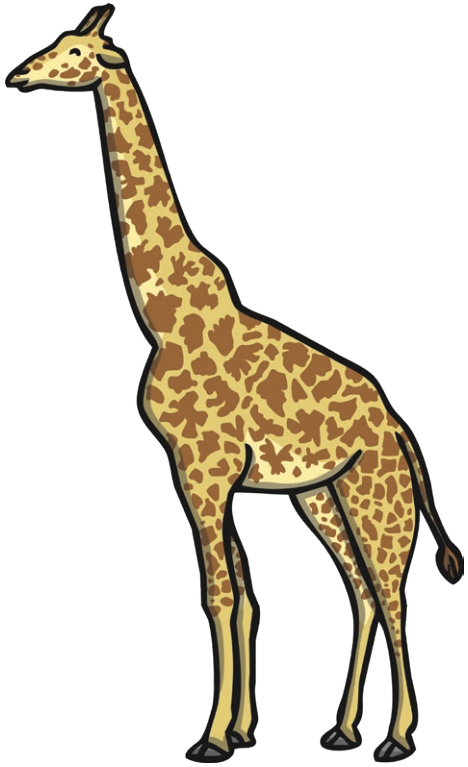

cubes tall

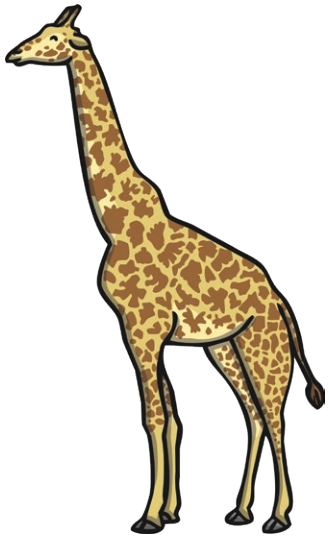

cubes tall

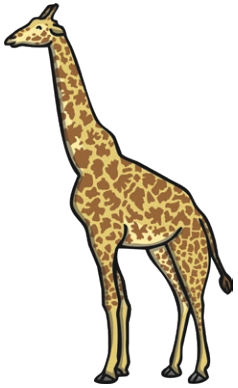

cubes tall