Vehicle Block Diagram

Amazing Fact

In 1861, the word 'helicopter' was first used for a machine which did not actually lift off the ground.

Challenge

Use the information on the activity sheet to make a block graph. For each vehicle, colour one block. Make sure you use a different colour to represent each vehicle.

1. Which vehicle appears the most? _____
2. Which vehicle appears the least? _____
3. How many tractors and trains are there altogether? _____
4. What is the difference between the number of cars and the number of helicopters? _____
5. Which two types of vehicle total 10? _____
6. What is the difference between the number of buses and the number of tractors? _____

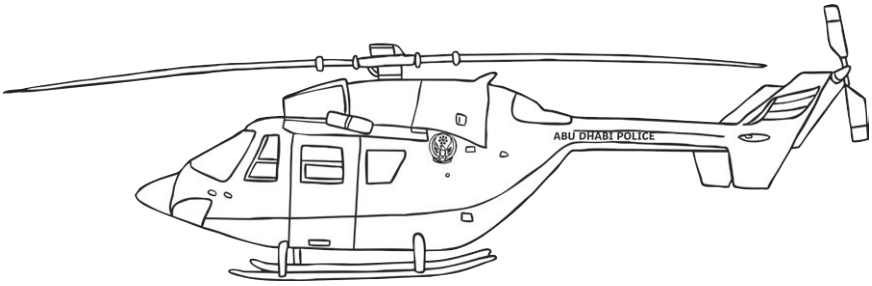

You could also try to find out:

- what helicopters are used for;
- who built the first flying helicopter;
- how helicopters work.

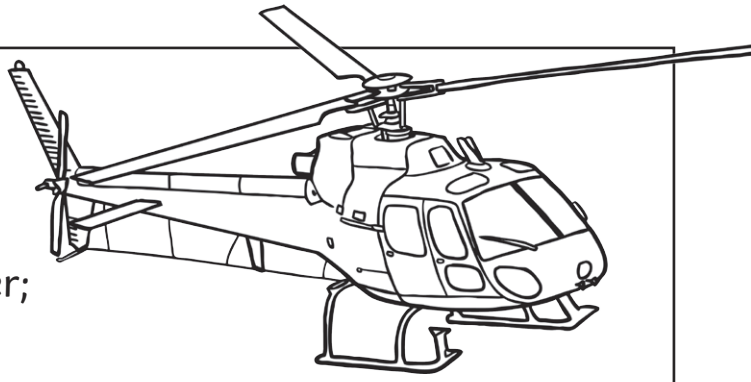

visit twinkl.com

Vehicle Block Diagram

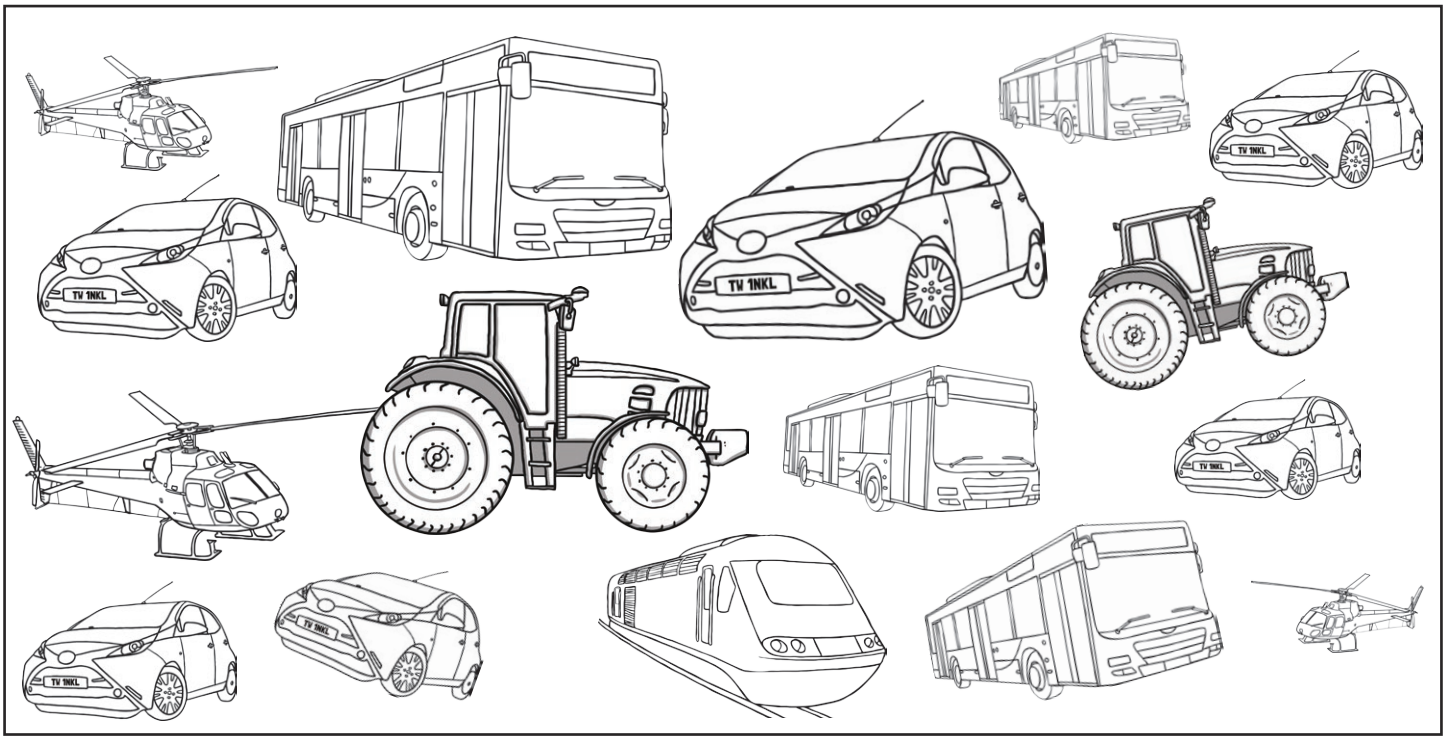

Colour a box for each vehicle that you find.

6					
5					
4					
3					
2					
1					
	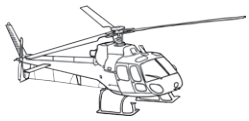	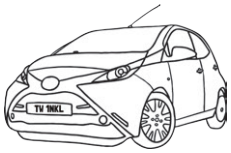	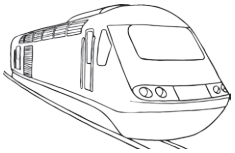	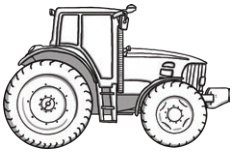	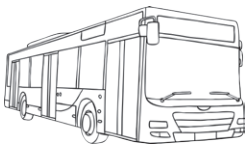

visit twinkl.com

Vehicle Block Diagram **Answers**

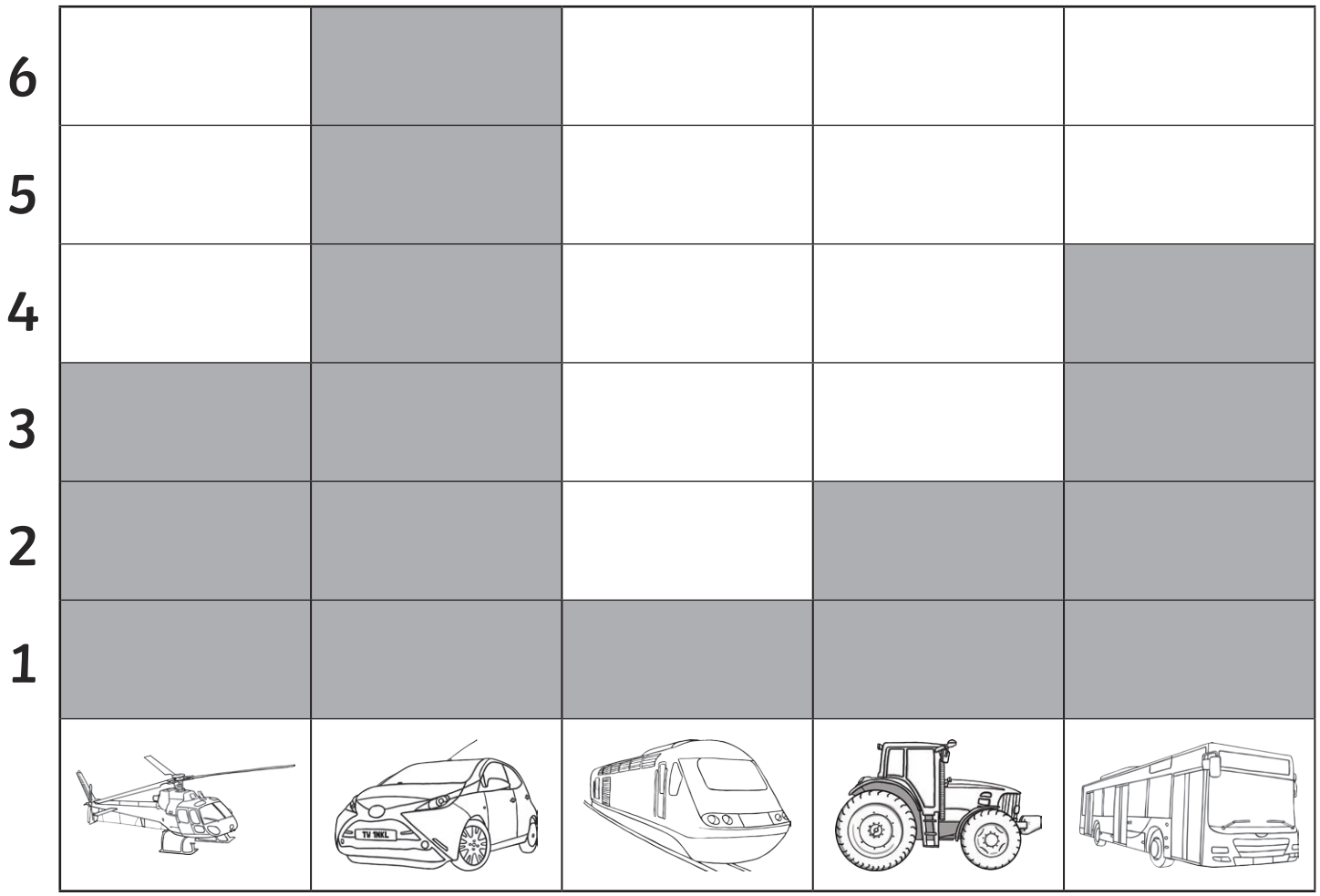

1. Which vehicle appears the most?
   cars
2. Which vehicle appears the least?
   trains
3. How many tractors and trains are there altogether?
   3
4. What is the difference between the number of cars and the number of helicopters?
   3
5. Which two types of vehicle total 10?
   cars and buses
6. What is the difference between the number of buses and the number of tractors?
   2

visit twinkl.com