Colourful Charts

To interpret and construct simple pictograms, tally charts, block diagrams and simple tables.

Colour to complete the pictogram and block diagram.

Favourite Colours in Class 2

Yellow	○ ○ ○ ○ ○ ○ ○ ○
Green	○ ○ ○ ○ ○ ○ ○ ○
Red	○ ○ ○ ○ ○ ○ ○ ○
Orange	○ ○ ○ ○ ○ ○ ○ ○
Blue	○ ○ ○ ○ ○ ○ ○ ○
Purple	○ ○ ○ ○ ○ ○ ○ ○

○ = 1 child

Yellow	Green	Red	Orange	Blue	Purple
𝍸 I	III	𝍸 III	𝍸	𝍸 II	IIII

Favourite Colours in Class 2

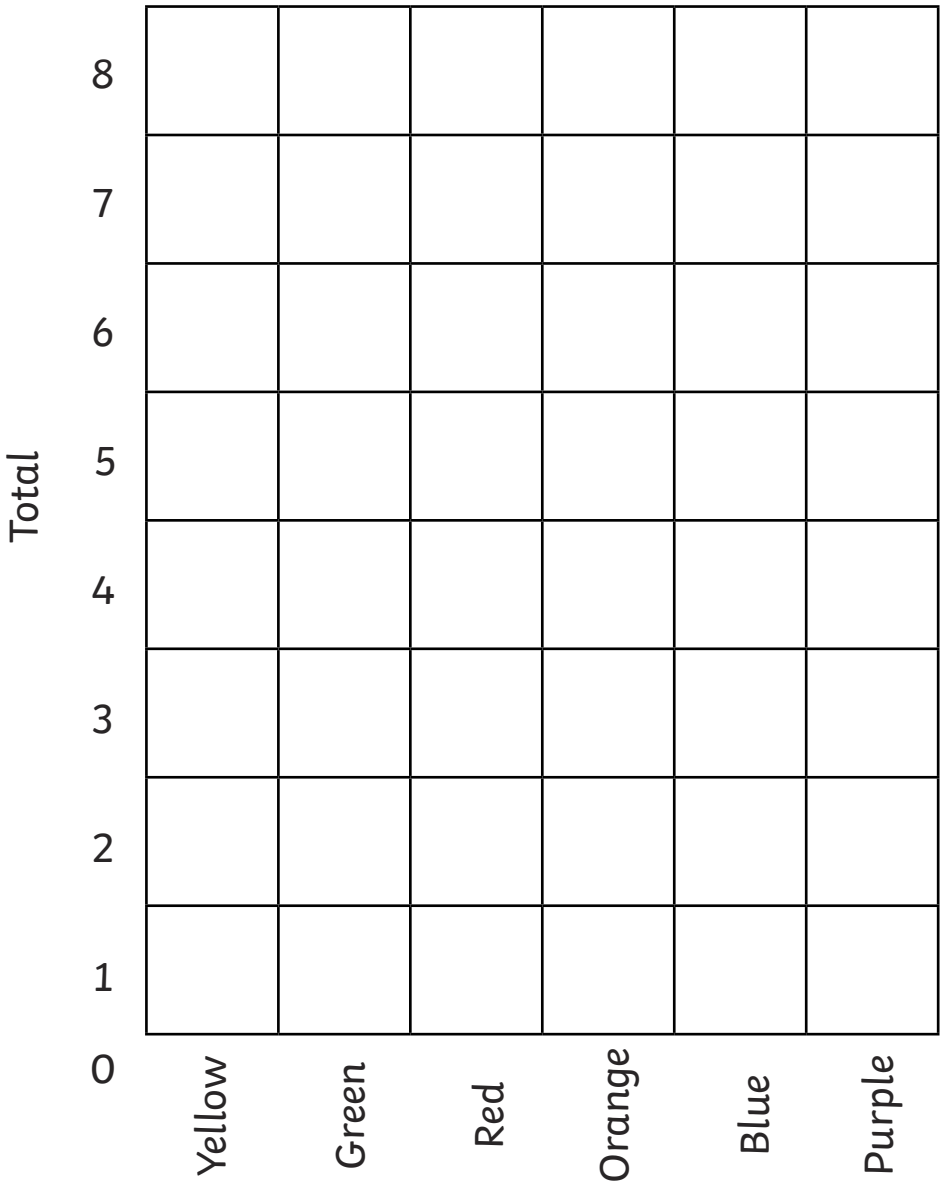

_____ children chose yellow.

_____ children chose green.

_____ children chose red.

_____ children chose orange.

_____ children chose blue.

_____ children chose purple.

Colourful Charts **Answers**

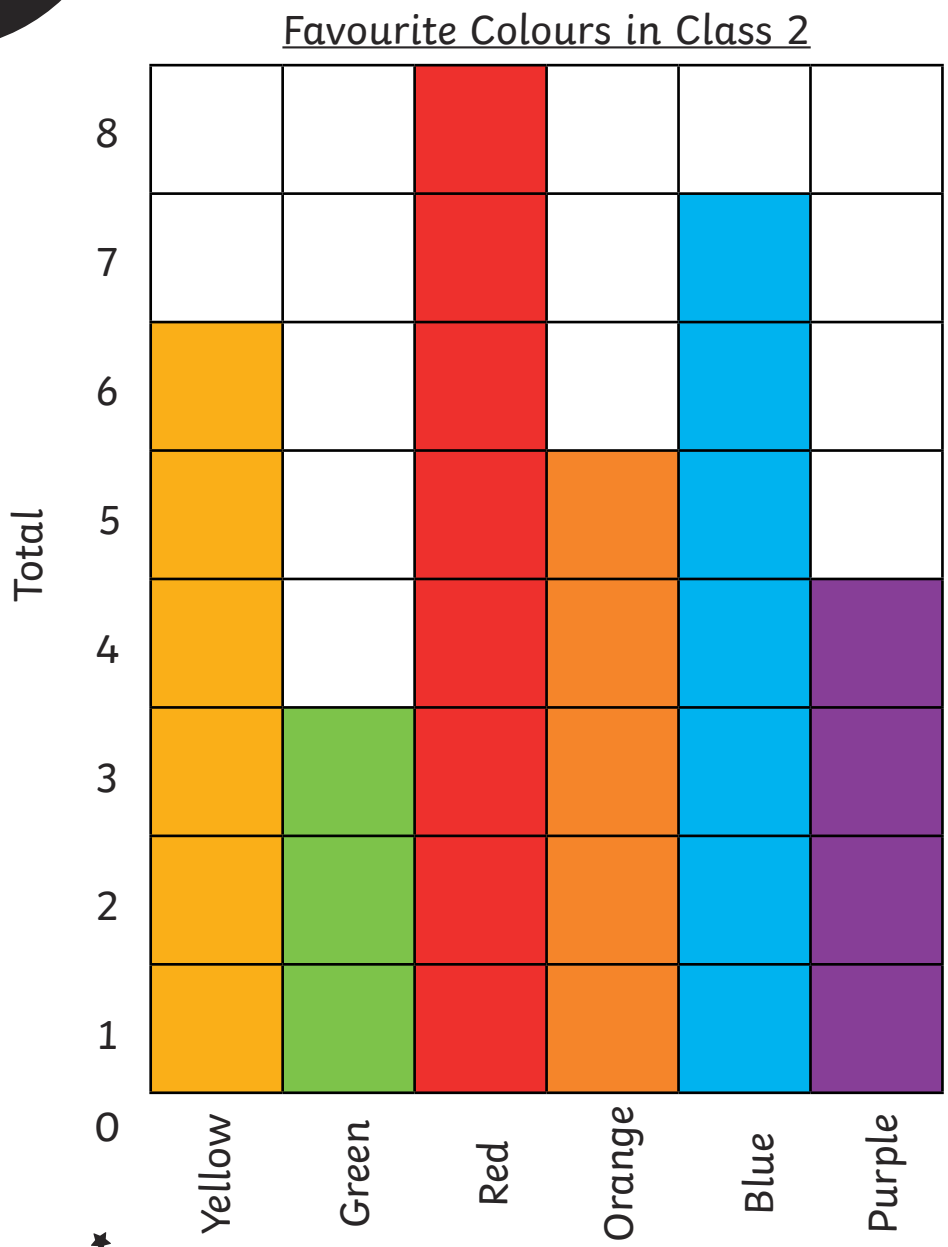

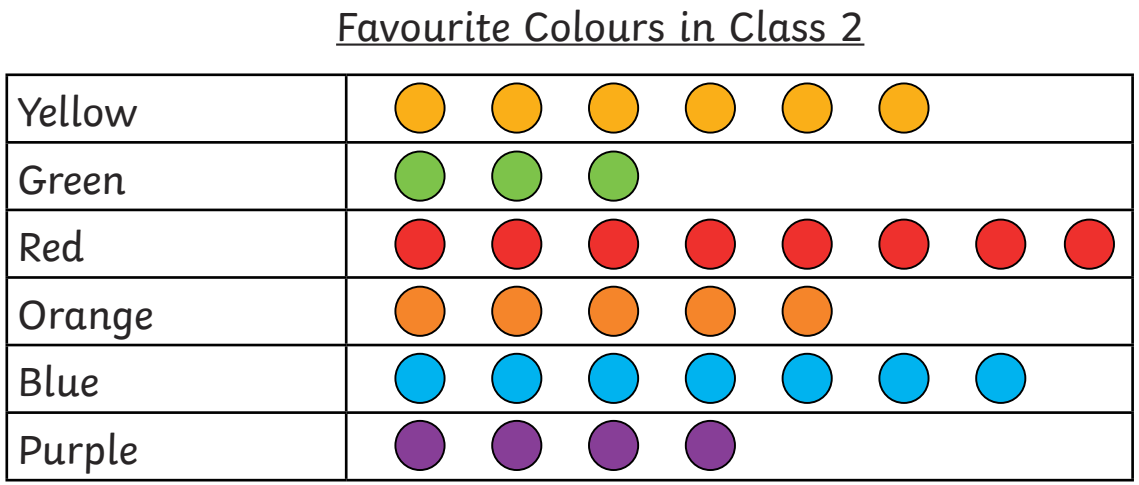

6 children chose yellow.

3 children chose green.

8 children chose red.

5 children chose orange.

7 children chose blue.

4 children chose purple.

Colourful Charts

To interpret and construct simple pictograms, tally charts, block diagrams and simple tables.

Colour to complete the pictogram and block diagram.

Favourite Colours in Class 2

Yellow	○ ○ ○ ○ ○ ○ ○
Green	○ ○ ○ ○ ○ ○ ○
Red	○ ○ ○ ○ ○ ○ ○
Orange	○ ○ ○ ○ ○ ○ ○
Blue	○ ○ ○ ○ ○ ○ ○
Purple	○ ○ ○ ○ ○ ○ ○

○ = 2 children

Yellow	Green	Red	Orange	Blue	Purple
卌 III	卌 卌 I	卌 IIII	卌 II	卌 I	卌 卌 II

Favourite Colours in Class 2

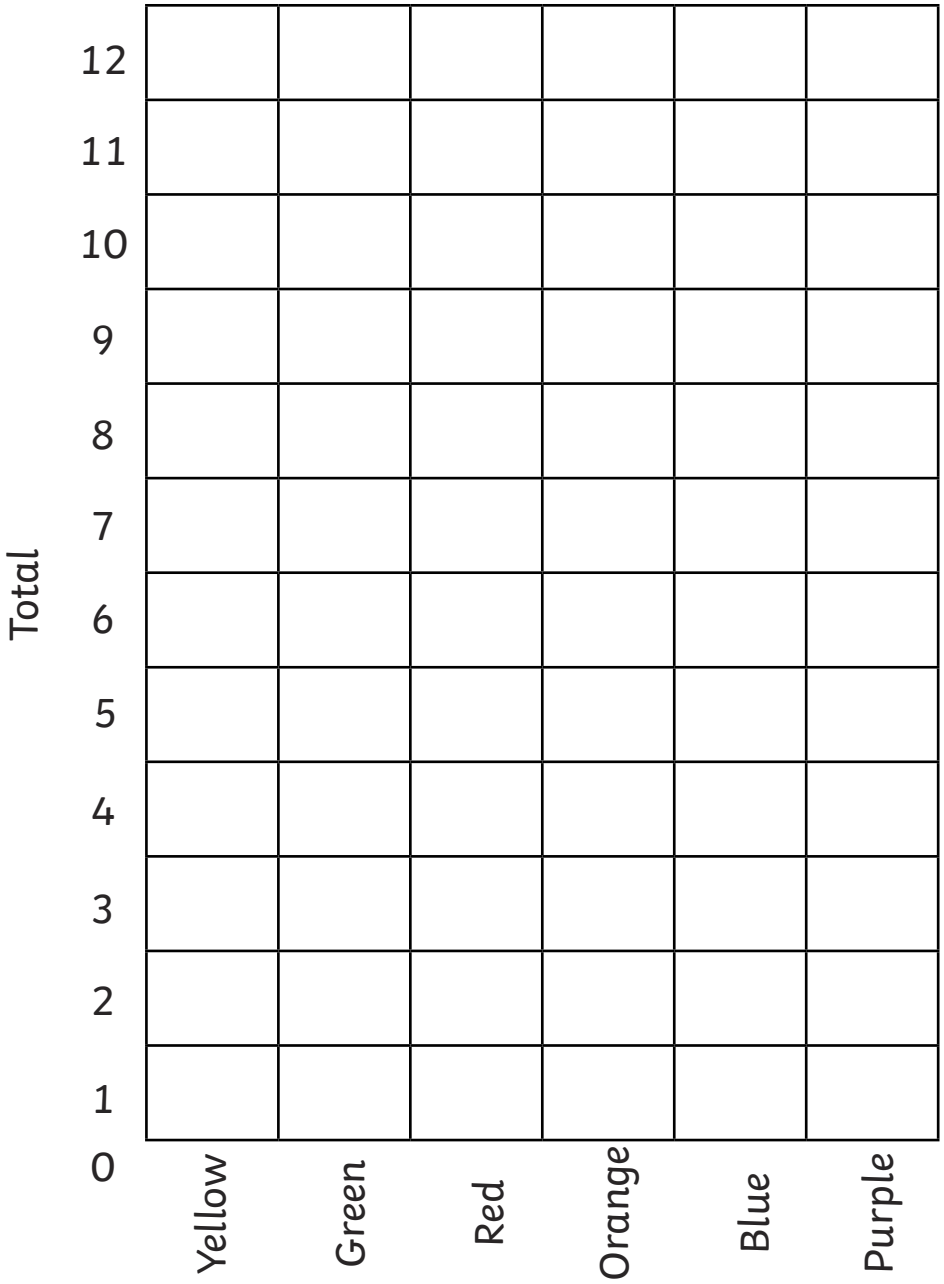

_____ children chose yellow.

_____ children chose green.

_____ children chose red.

_____ children chose orange.

_____ children chose blue.

_____ children chose purple.

Colourful Charts **Answers**

Favourite Colours in Class 2

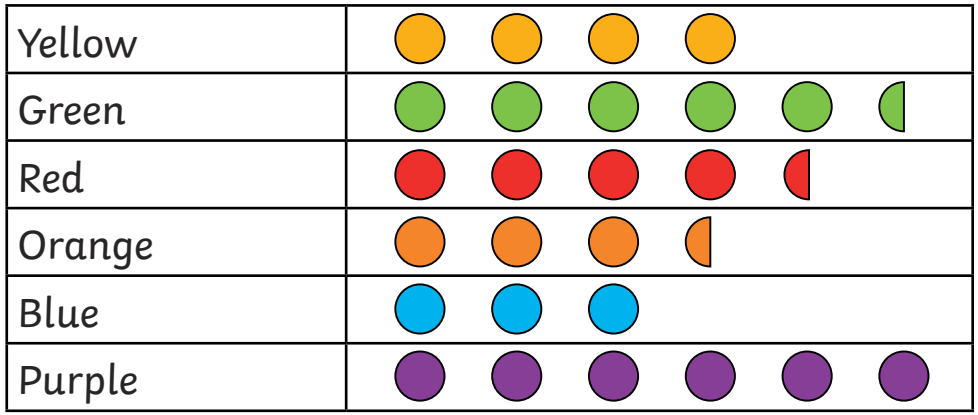

8 children chose yellow.

11 children chose green.

9 children chose red.

7 children chose orange.

6 children chose blue.

12 children chose purple.

Favourite Colours in Class 2

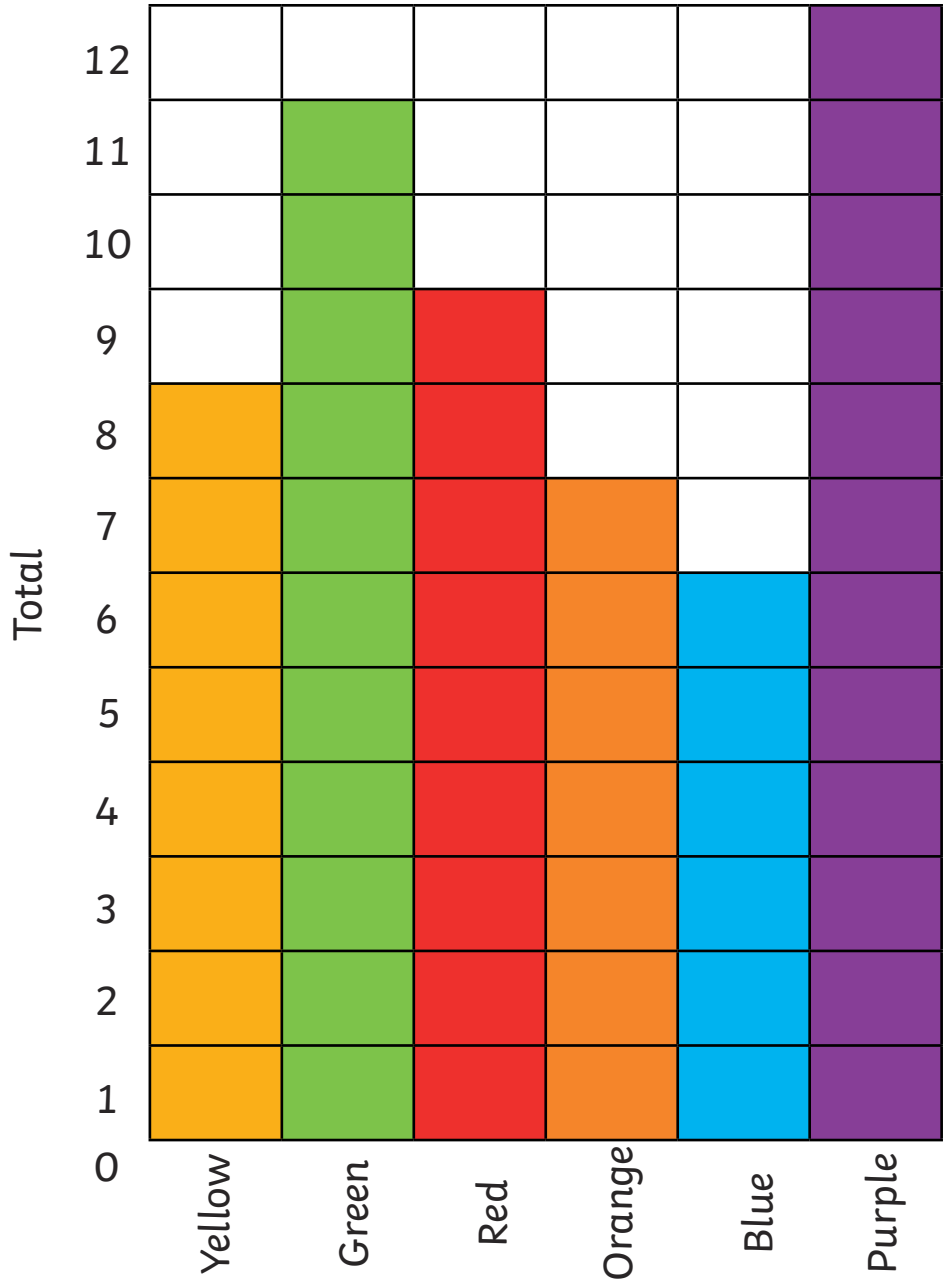

Colourful Charts

To interpret and construct simple pictograms, tally charts, block diagrams and simple tables.

Colour to complete the pictogram and block diagram.

Favourite Colours in Class 2

Yellow	○ ○ ○ ○ ○ ○ ○
Green	○ ○ ○ ○ ○ ○ ○
Red	○ ○ ○ ○ ○ ○ ○
Orange	○ ○ ○ ○ ○ ○ ○
Blue	○ ○ ○ ○ ○ ○ ○
Purple	○ ○ ○ ○ ○ ○ ○
Pink	○ ○ ○ ○ ○ ○ ○

○ = 5 children

Yellow	Green	Red	Orange	Blue	Purple	Pink
卌 卌	卌 卌 卌	卌	卌	卌 卌 卌 卌 卌	卌 卌	卌 卌 卌 卌 卌 卌

Favourite Colours in Class 2

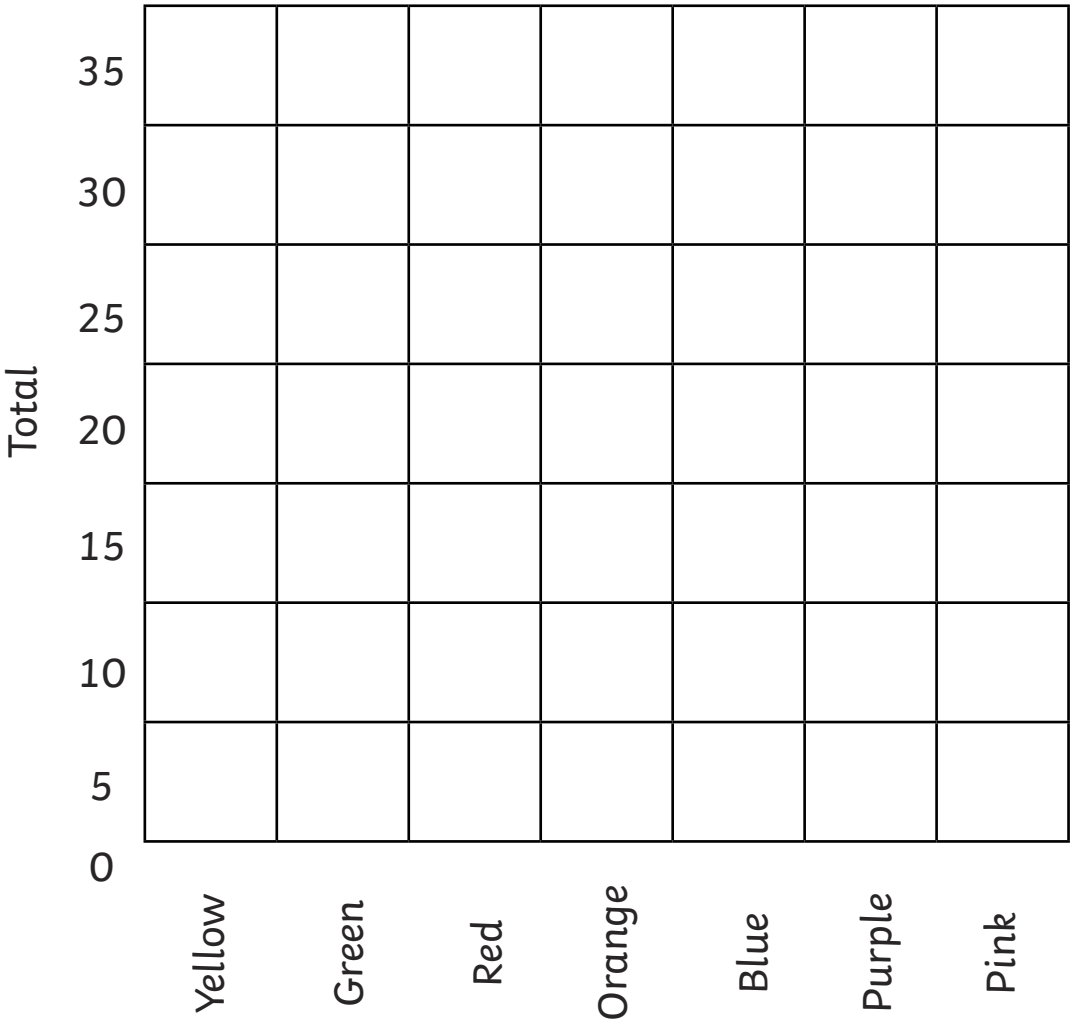

_____ children chose yellow and red.

_____ children chose green and red.

_____ children chose red and purple.

_____ children chose orange and pink.

_____ children chose blue and yellow.

_____ children chose purple and green.

_____ children chose pink and purple.

Which colour was the most popular?

_____

Which colour was the least popular?

_____

How many more children preferred pink to orange?

_____

How many more children preferred blue to yellow?

_____

Colourful Charts **Answers**

Favourite Colours in Class 2

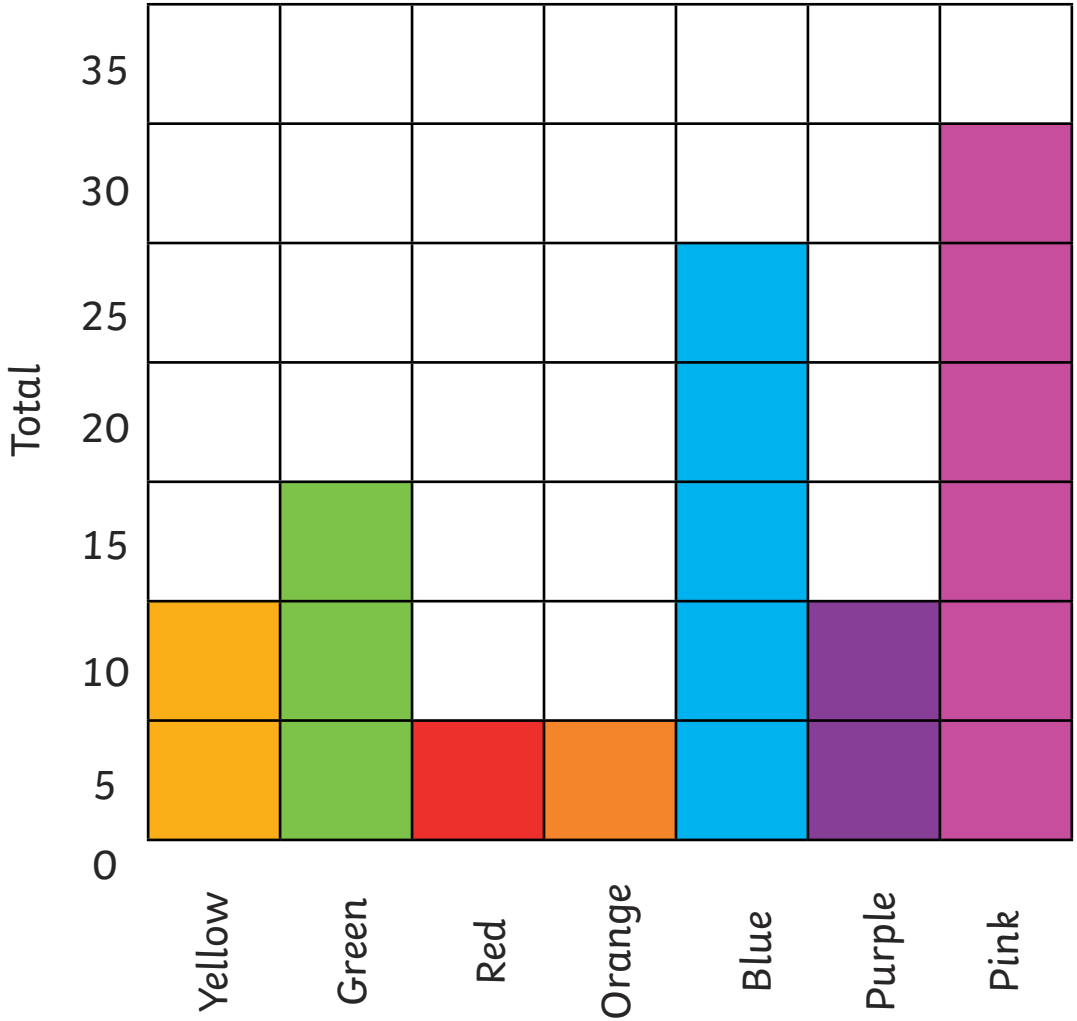

Favourite Colours in Class 2

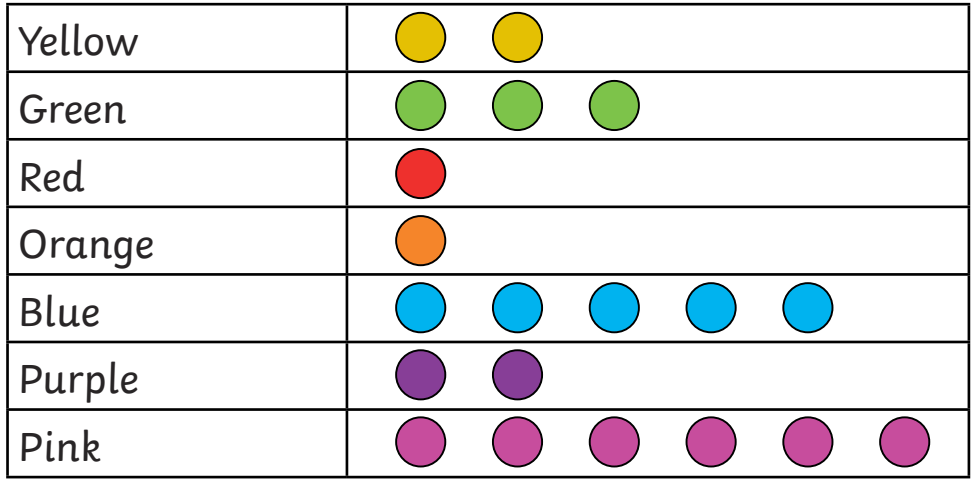

15 children chose yellow and red.
20 children chose green and red.
15 children chose red and purple.
35 children chose orange and pink.
35 children chose blue and yellow.
25 children chose purple and green.
40 children chose pink and purple.
Which colour was the most popular? ***pink***
Which colour was the least favourite? ***red and orange***
How many more children preferred pink to orange? **20**
How many more children preferred blue to yellow? **15**