Target: To find 1 more and recognise numbers 0 – 4.

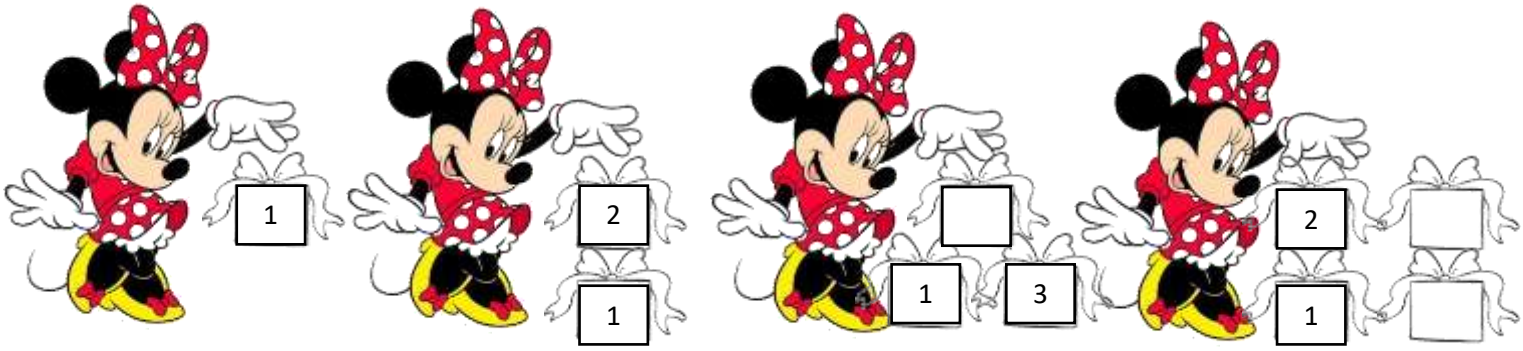

Minnie is counting presents, give labels to the presents following the number sequence.

Minnie is counting the number of pomp pom shakes she makes.

Help her to count using the number line to add 1 more each time

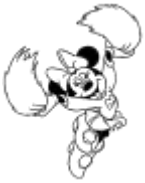

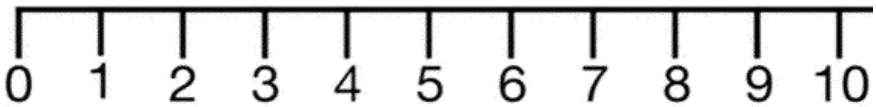

0 + 1 =

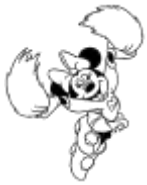

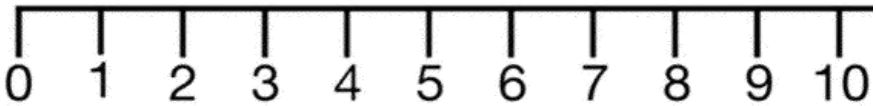

1 + 1 =

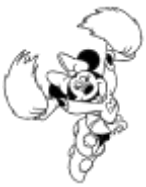

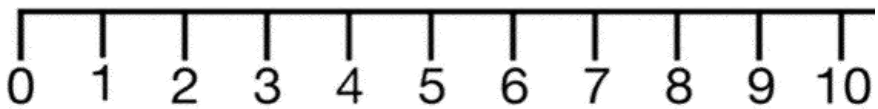

2 + 1 =

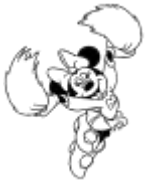

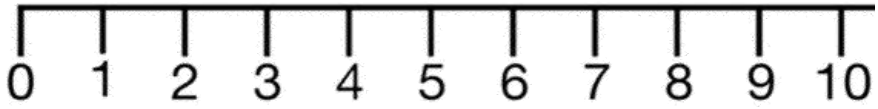

3 + 1 =