# Year 3 Statistics

## Activity Booklet

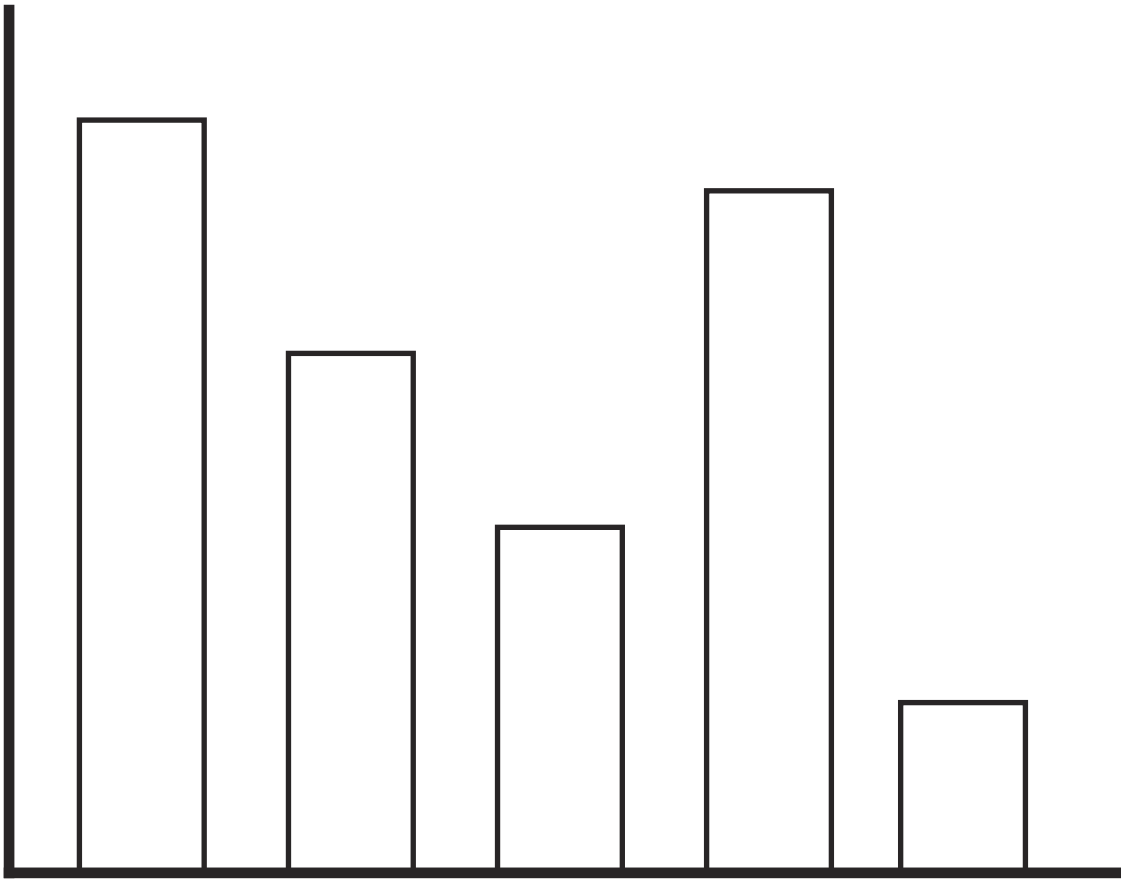

visit twinkl.com

# Year 3 Statistics Learning from Home Maths Activity Booklet

**Year 3 Programme of Study – Statistics**


| Statutory Requirements | Activity Sheet | Page Number | Notes |
|---|---|---|---|
| Interpret and present data using bar charts, pictograms and tables. | Collecting and Presenting Data | 1 - 2 | |
| | Favourite Colour Tally and Bar Chart Activity Sheet | 3 - 5 | |
| Solve one-step and two-step questions using information presented in scaled bar charts and pictograms and tables. | Garden Birds Bar Graph | 6 - 8 | |
| | Reading Pictograms | 9 - 11 | |

# Collecting and Presenting Data

30 children were asked to choose what their favourite activity for a free afternoon at home would be. Here are their answers.

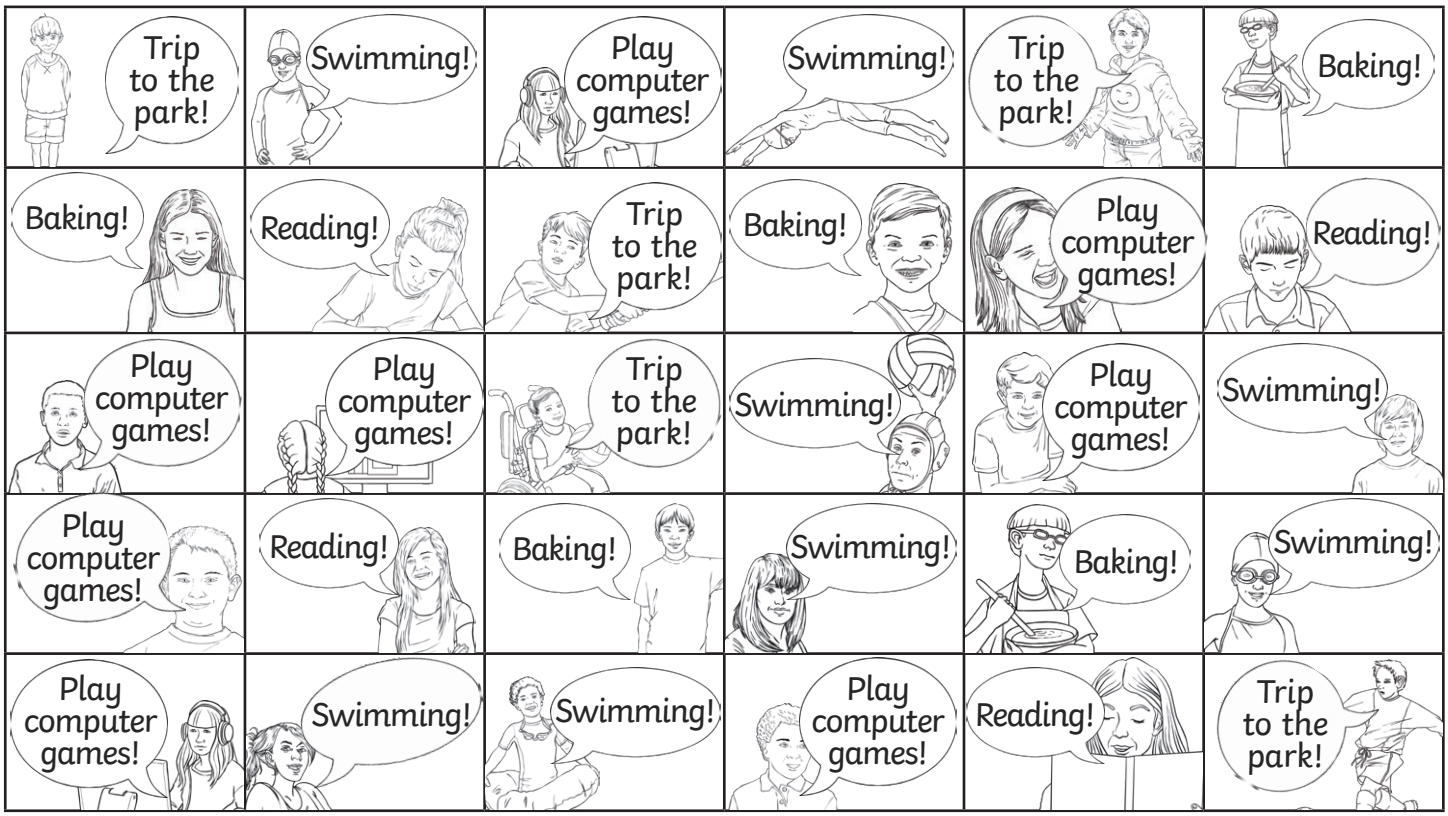


1. Fill in the tally chart and then calculate the total of each response.
2. Draw a bar chart to present your data.

| Activity | Tally | Total |
|---|---|---|
| Swimming | | |
| Trip to the park | | |
| Play computer games | | |
| Baking | | |
| Reading | | |

**Bar Chart to Show Favourite Free Time Activity**



visit twinkl.com

# Favourite Colour Bar Graph and Tallying

Here is a tally chart to show the favourite colour of a group of children.

| Colour | Number of Children | |
|---|---|---|
| Red | | 8 |
| Orange | | 9 |
| Yellow | | 5 |
| Blue | | 2 |
| Purple | | 1 |
| Green | | 7 |

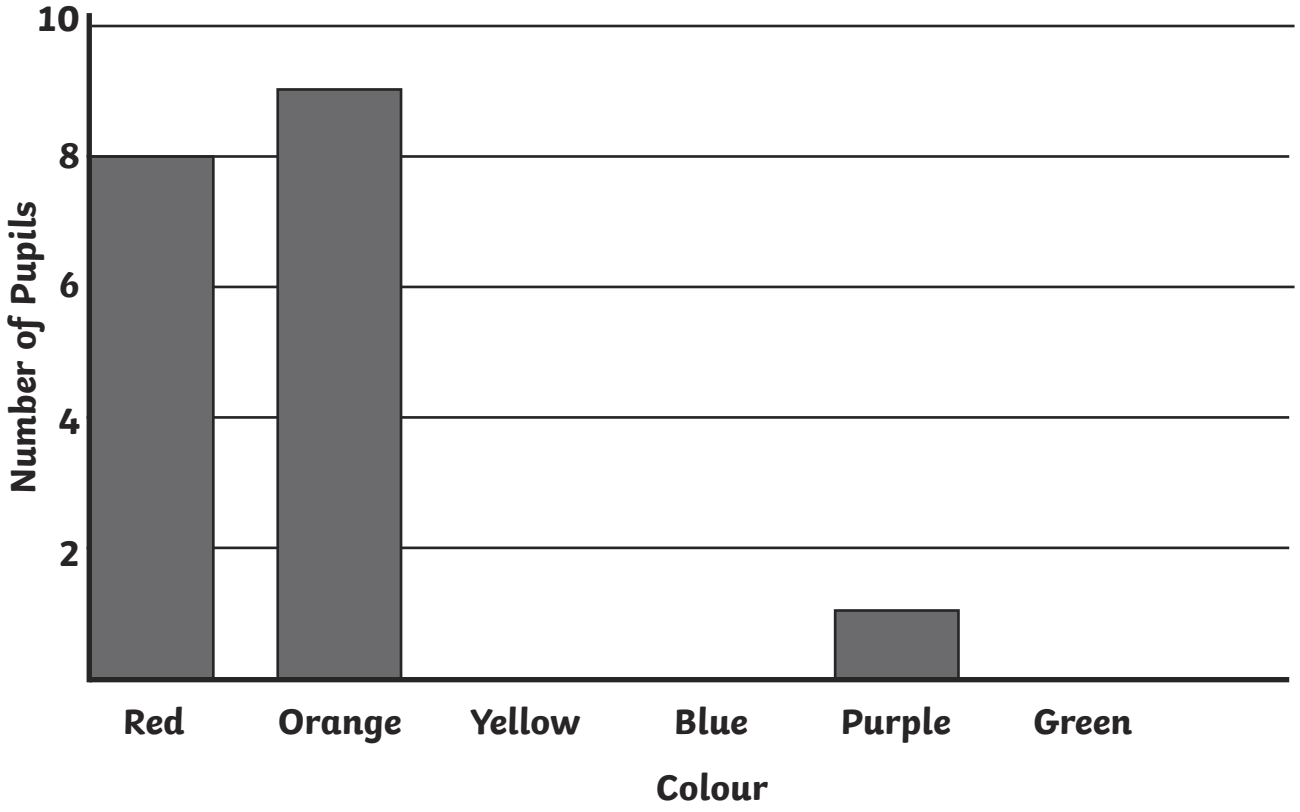

Complete the tally chart and bar charts.

visit twinkl.com

# Favourite Colour Bar Graph and Tallying

1. Which colour was the second most favourite?

_____

2. Which colours have a difference of 1 vote?

_____

3. How many more children voted for red than they did blue?

_____

4. How many children were asked about their favourite colour?

_____

5. Write the colours in order from favourite to least favourite.

_____

_____

6. Which colours received over 5 votes?

_____

7. Which colour was least favourite?

_____



visit twinkl.com

# Garden Bird Graph

Complete the bar graph using the information below and then answer the questions about the graph.

| Garden Bird | Tally |
|---|---|
| Robin 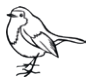 | \|\|\|\| |
| Chaffinch 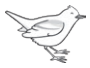 | ~~\|\|\|\|~~ |
| Magpie 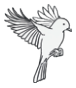 | \|\|\| |
| Blue tit 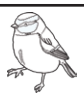 | \|\| |
| Pigeon 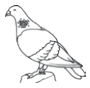 | \| |

| | | | | | |
|---|---|---|---|---|---|
| 5 | | | | | |
| 4 | | | | | |
| 3 | | | | | |
| 2 | | | | | |
| 1 | | | | | |
| | 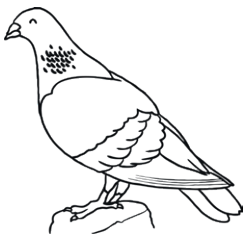 | 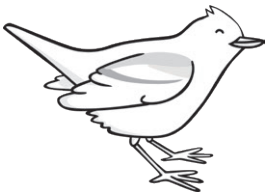 | 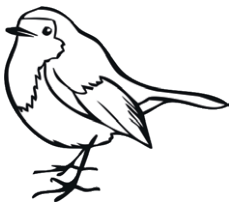 | 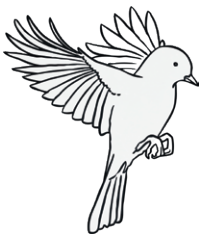 | 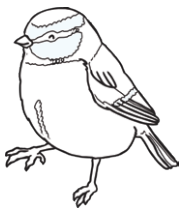 |



visit twinkl.com

# Questions

1.

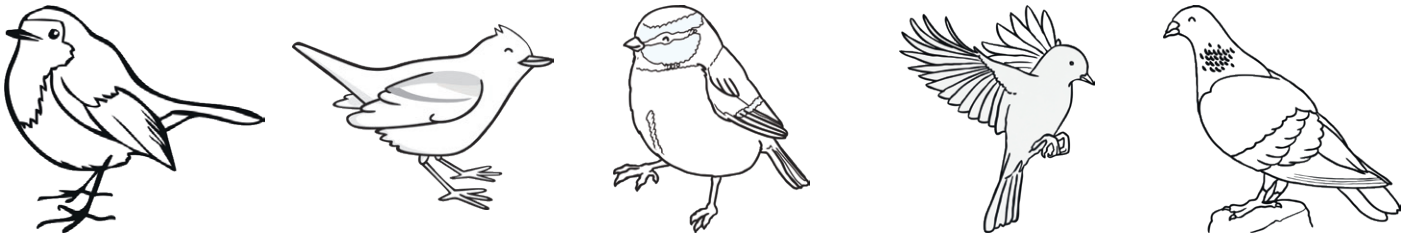

Which garden bird was seen the most?

2.

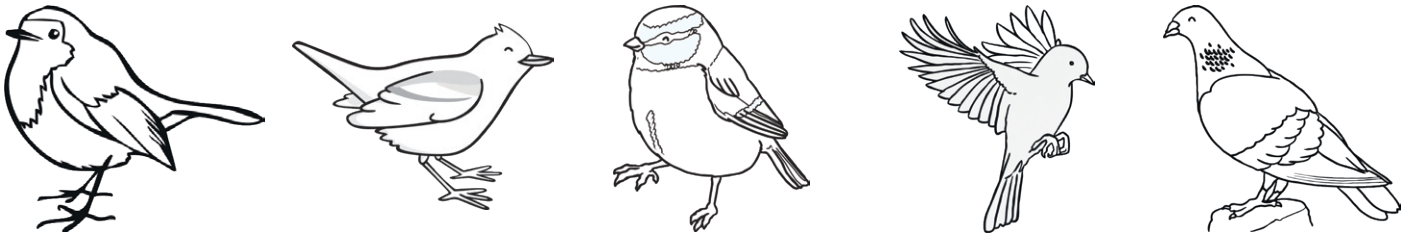

Which garden bird was seen the least?

3. How many were there altogether? _____

4. How many robins and chaffinches were seen? _____

5. How many more robins than blue tits were seen? _____

6. How many fewer pigeons than magpies were seen? _____



visit twinkl.com

# Reading Pictograms

The following pictogram shows the number of hours spent playing computer games by 6 children in one week. Can you answer the questions below?

Key = 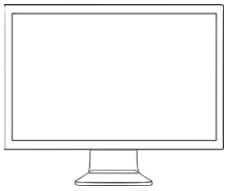 = 2 hours 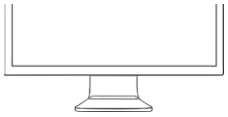 = 1 hour

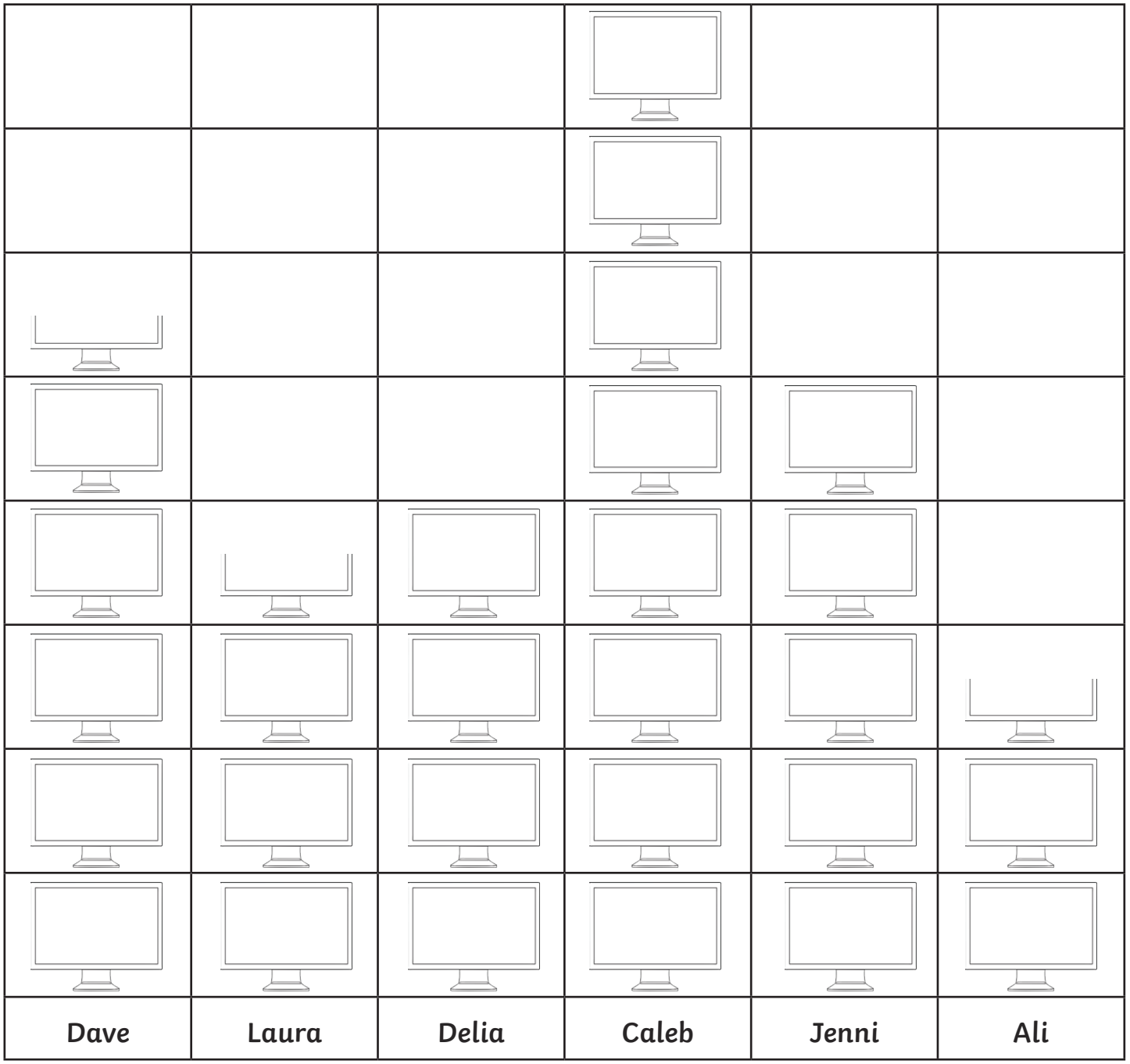




visit twinkl.com

# Reading Pictograms

1. Who played computer games for the longest amount of time?

   _____

2. What is the difference in hours between the person who played the least and the person who played the most?

   _____

3. Who played the most? Dave, Laura and Delia, or Caleb, Jenni and Ali.

   _____

4. How many children spent **less than** 8 hours playing games?

   _____

5. What was the total number of hours played on computer games?

   _____



visit twinkl.com