Miss Sheridan's Maths Homework

Due Wednesday 13th May 2015

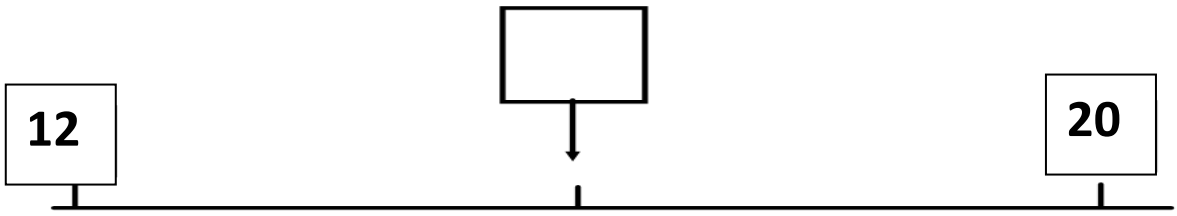

Can you find half way between 12 and 20?

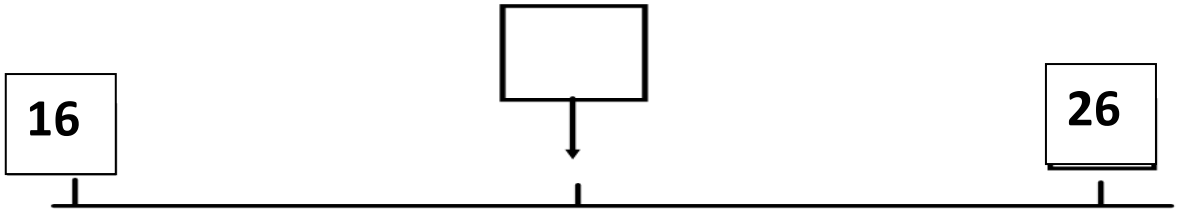

Can you find half way between 16 and 26?

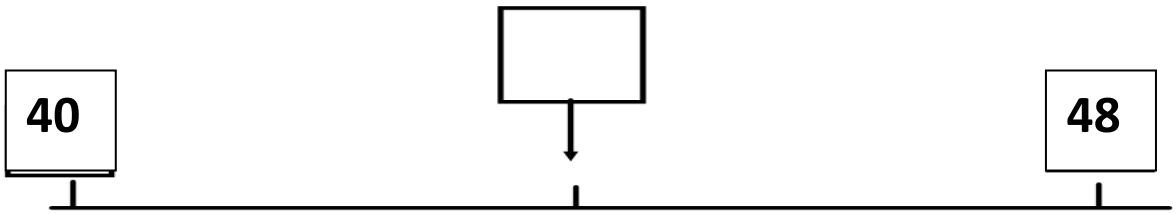

Can you find half way between 40 and 48?

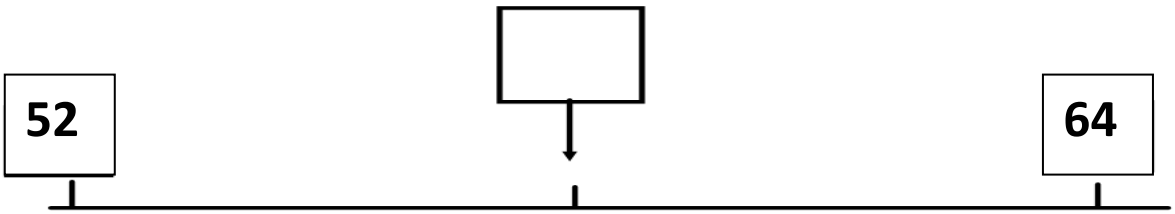

Can you find half way between 52 and 64?