Year 1—Homework

L.O. I can use the greater than, less than and equal to signs.

Draw the symbols around the cubes to show greater than, less than or equal to.

1.

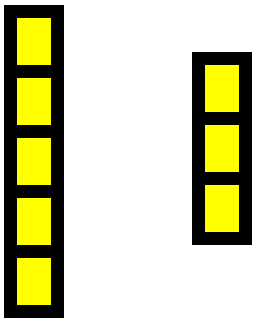

2.

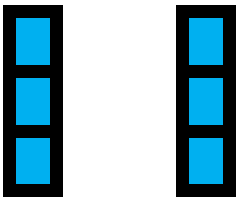

3.

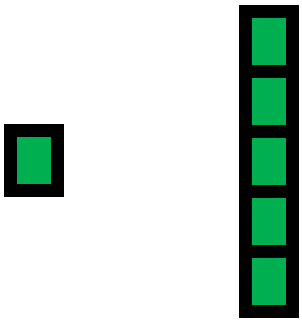

4.

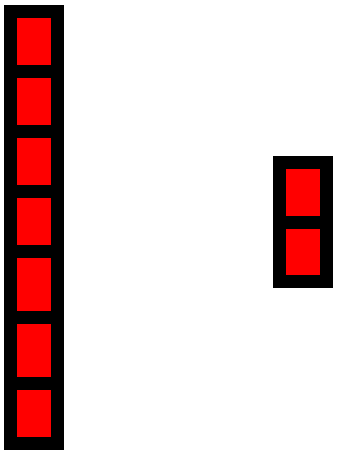

5.

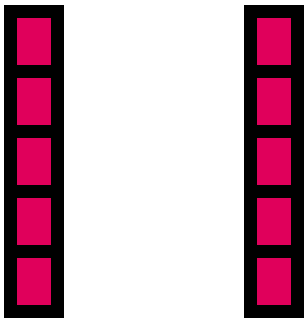

6.

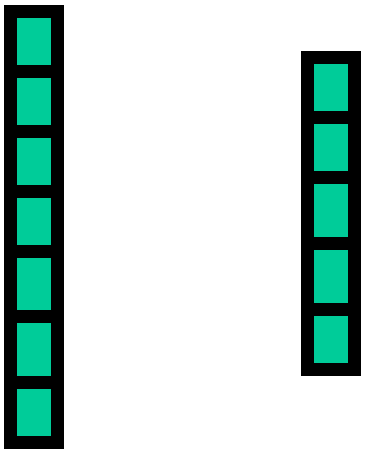

Draw the correct symbol in each box.

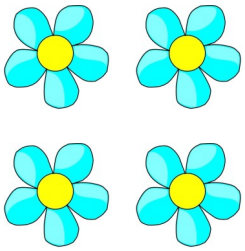

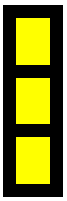

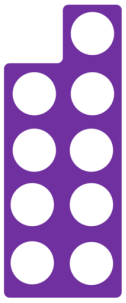

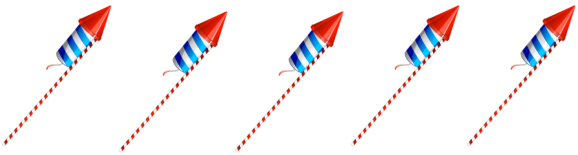

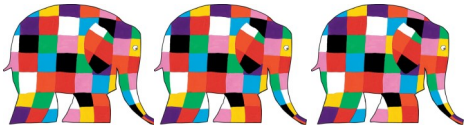

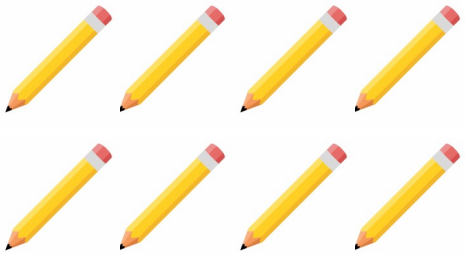

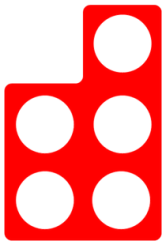

10

7

Complete the sentences.

1.

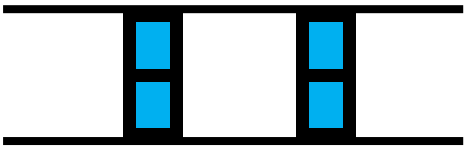

is _____

2.

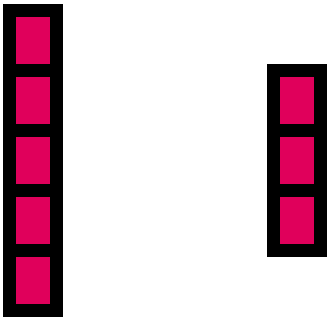

is _____

3.

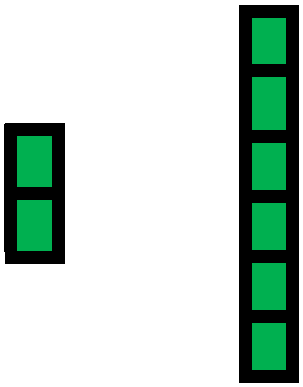

is _____

Write or draw to make the statements true.

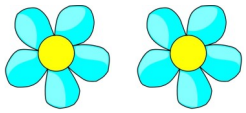

Is less than

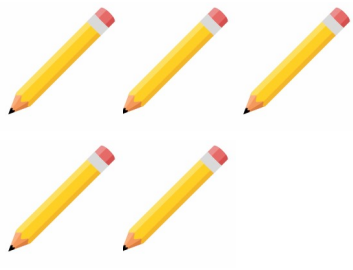

Is greater than

Is equal to 9

>

11 <

= 14

List all possibilities:

10 > _____